Eleven Plus Maths Worksheet – Sum of Digits

QUESTION	
	The sum of the digits in the number 903 135 is a. 210 b. 21 c. 35 d. 0
HINT	
	The sum of the digits in the number 903 135 is: 9 + 3 + 1 + 3 + 5 = 21
ANSWER	
	b

© Extra Tuition Centre
English ✷ Maths ✷ Reading ✷ Spelling ✷ 11 Plus ✷ SATs ✷ GCSE Help and Preparation ✷ Age 6 – 16 ✷ Holiday Courses
Website: www.extratuition.com 01474 321658 Free Phone 0800 917 4194