# Eleven Plus Maths Worksheet – Square Numbers

| QUESTION | |
|---|---|
| | Which one is a square number?<br><br>a. 12 b. 16 c. 2 d. 0 |
| HINT | |
| | Which one is a square number?<br><br>12 16 2 0<br><br>When a number is multiplied by itself the answer is called the square of the number.<br><br>4 x 4 = 16<br>16 is the square number. |
| ANSWER | |
| | b |

© Extra Tuition Centre
English ✷ Maths ✷ Reading ✷Spelling ✷ 11 Plus✷ SATs ✷ GCSE Help and Preparation ✷ Age 6 – 16 ✷ Holiday Courses
Website: www.extratuition.com 01474 321658 Free Phone 0800 917 4194