Eleven Plus Maths Worksheet – Shapes

QUESTION	
	How many sides has a cube? a. 12 b. 8 c. 3 d. 6
HINT	
	How many sides has a cube? _____ | Side B
_____|_____ | Front	Base	Back	Top
_____	_____	_____	_____
Side A
_____	 This is not a good cube. If you opened it out it would look like this. The cube has 6 sides or 6 faces.
ANSWER	
	d

© Extra Tuition Centre